Name: _____ Datum: _____

Zahlbilder zeichnen mit Lineatur

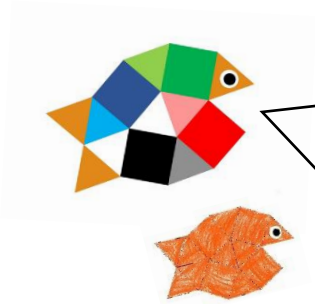

Zeichne Striche für Zehner und Punkte für Einer. Lasse immer nach „fünf" eine Lücke.

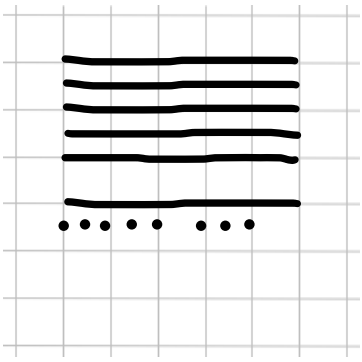

68

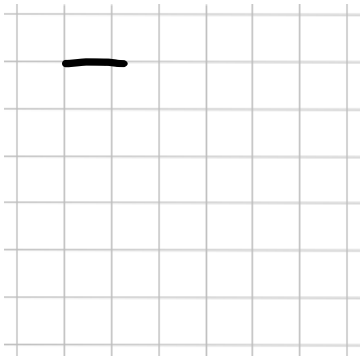

45

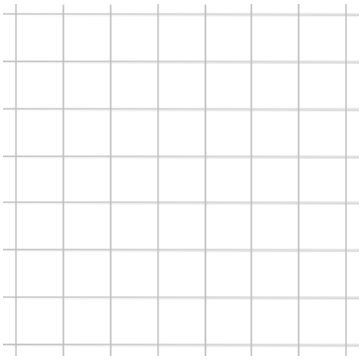

54

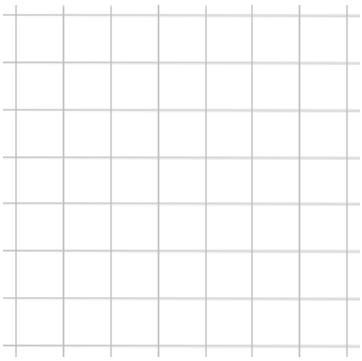

73

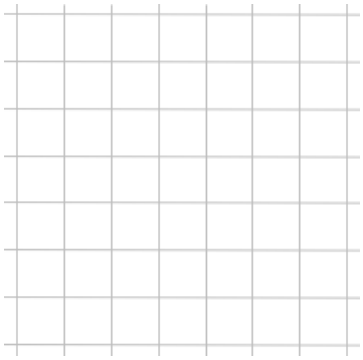

65

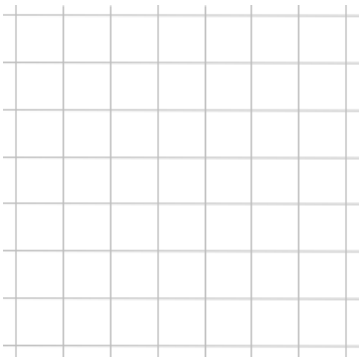

82

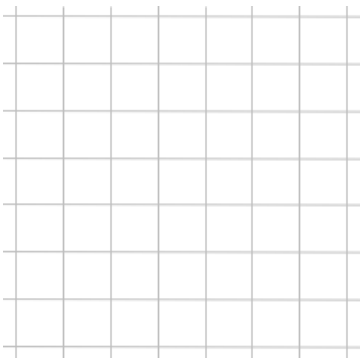

39

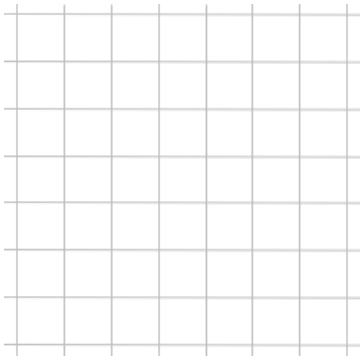

26

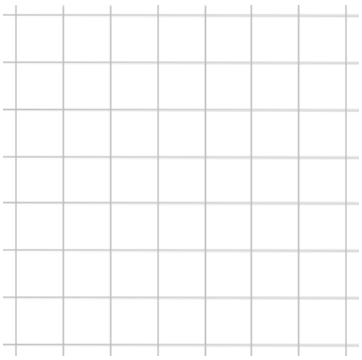

78

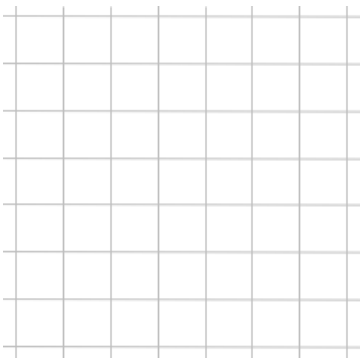

97

Lernvideo

Download von eduki.com mit eindeutiger Kennung 8483464. Nur zum Gebrauch im eigenen Unterricht. Weitergabe verboten.

Name: _____ Datum: _____

Zahlbilder zeichnen ohne Lineatur

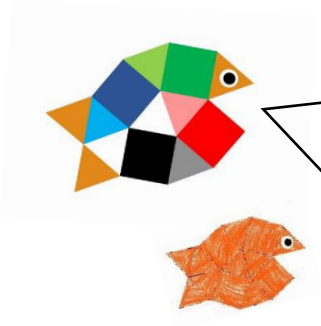

Zeichne Striche für Zehner und Punkte für Einer. Lasse immer nach „fünf" eine Lücke.

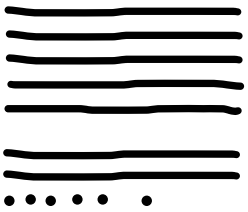

76

47	53	79
54	65	81
98	32	100

Lernvideo

Download von eduki.com mit eindeutiger Kennung 8483464. Nur zum Gebrauch im eigenen Unterricht. Weitergabe verboten.